How Many Sides?

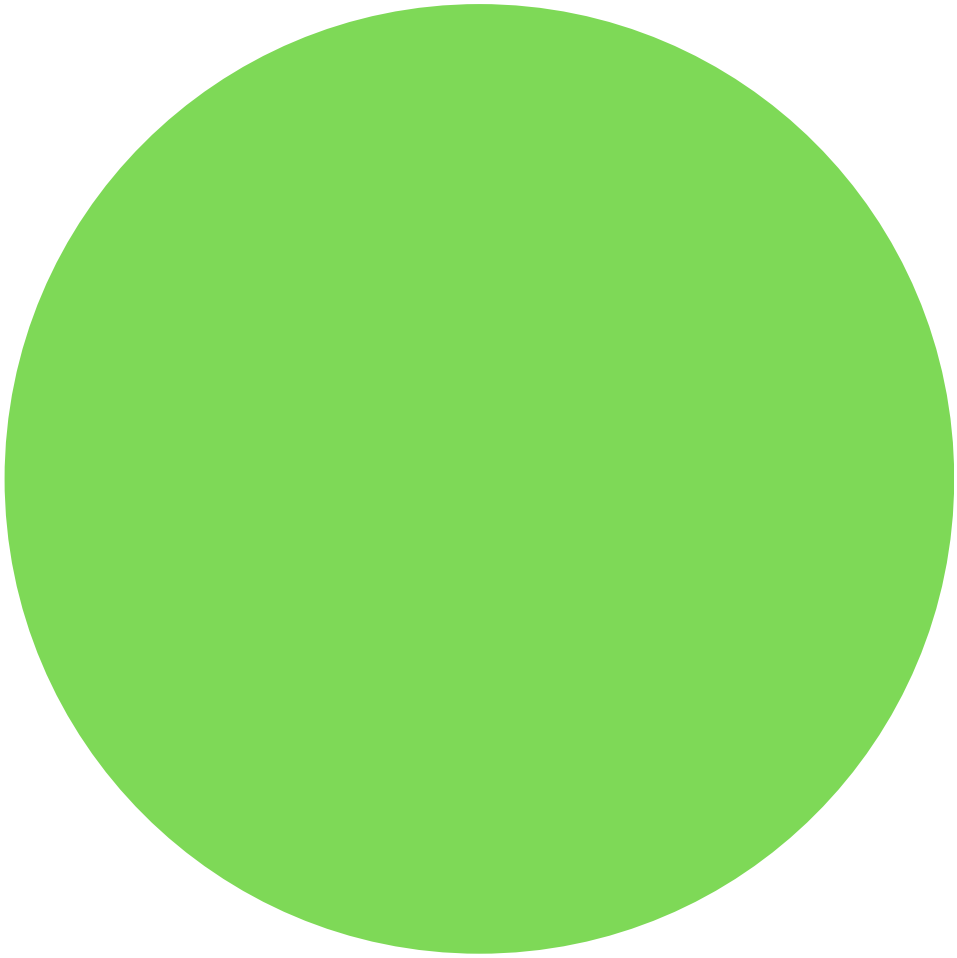

Circle the correct number of sides of each shapes.

1 0 2

How Many Sides?

Circle the correct number of sides of each shapes.

4 5 6

How Many Sides?

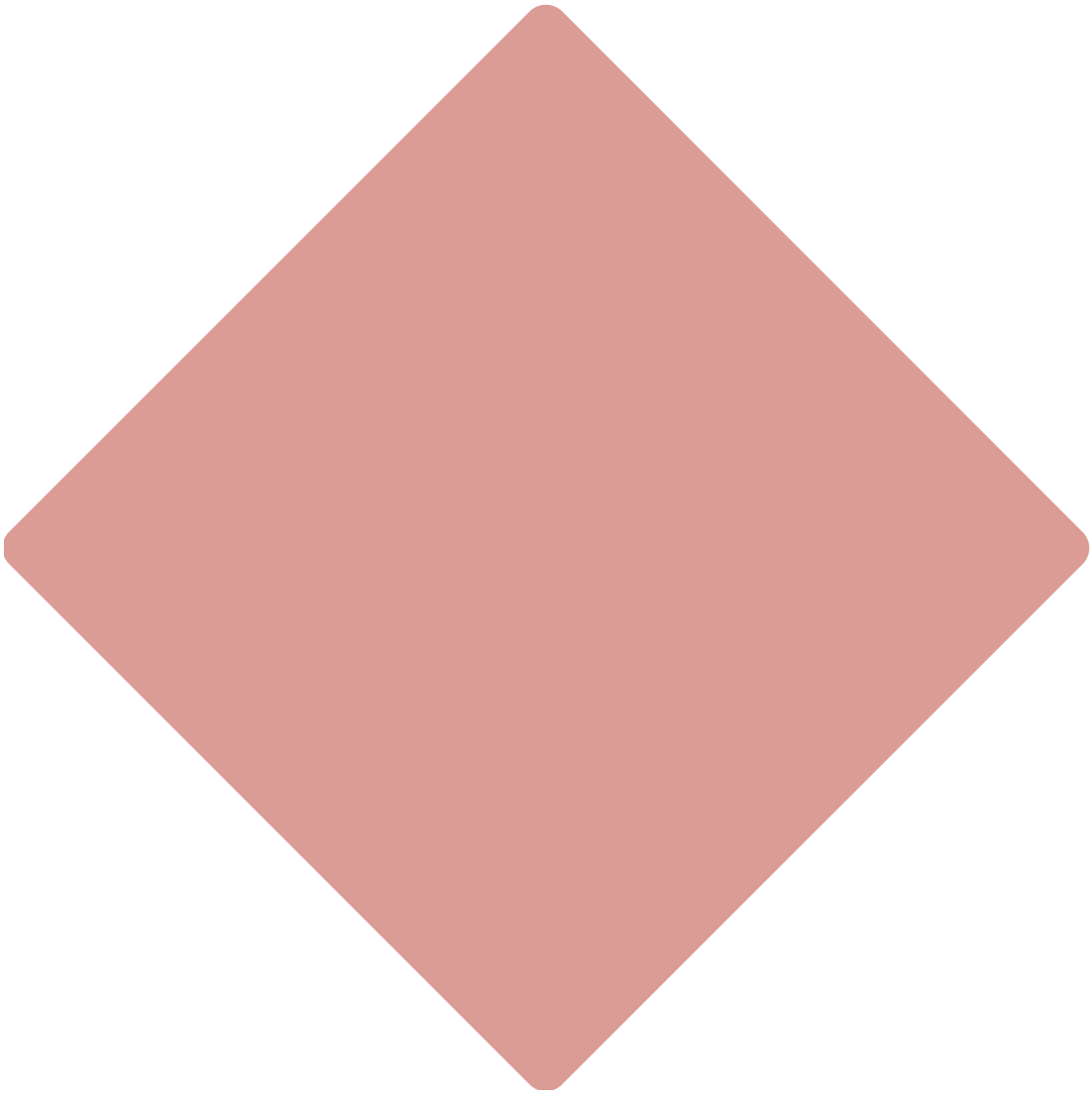

Circle the correct number of sides of each shapes.

3

6

4

How Many Sides?

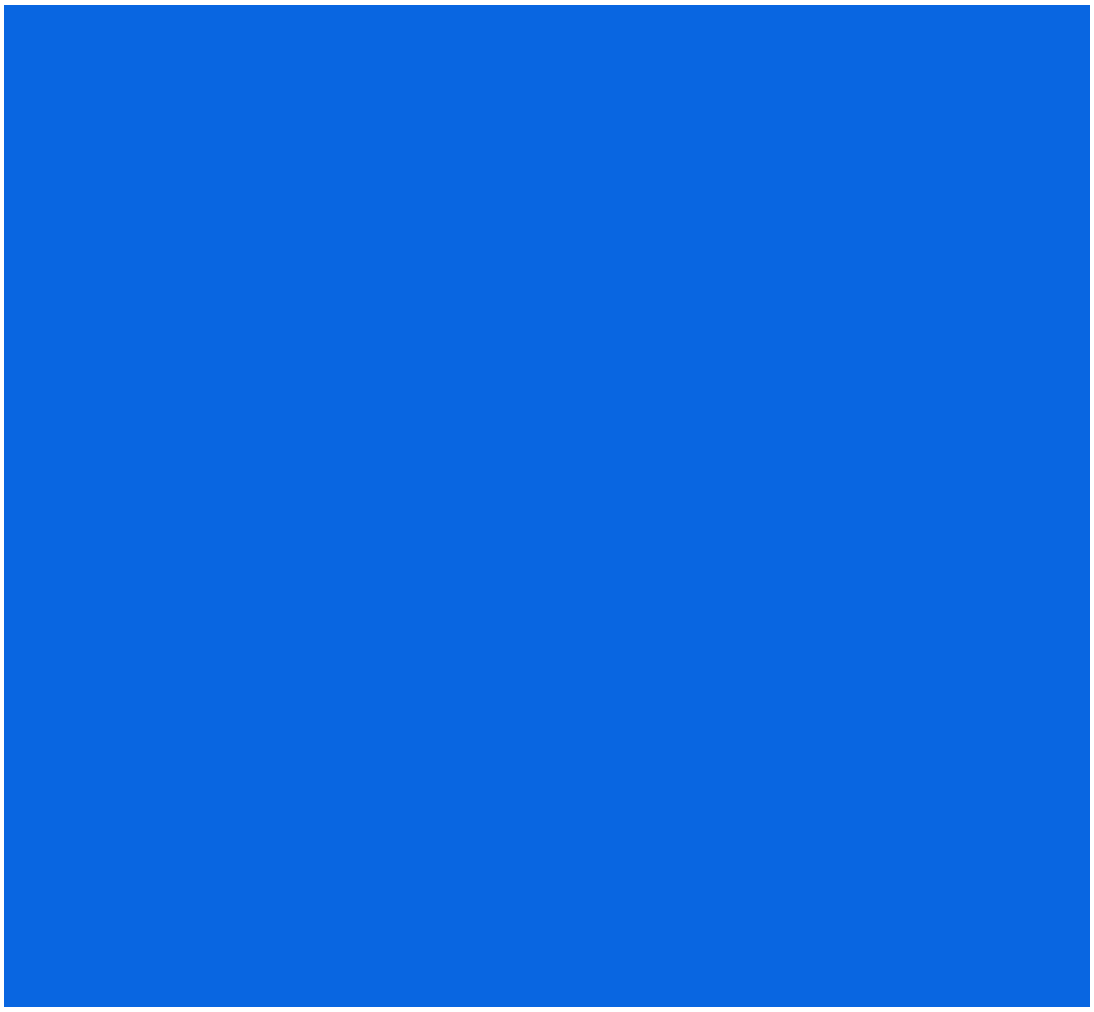

Circle the correct number of sides of each shapes.

1 4 2

How Many Sides?

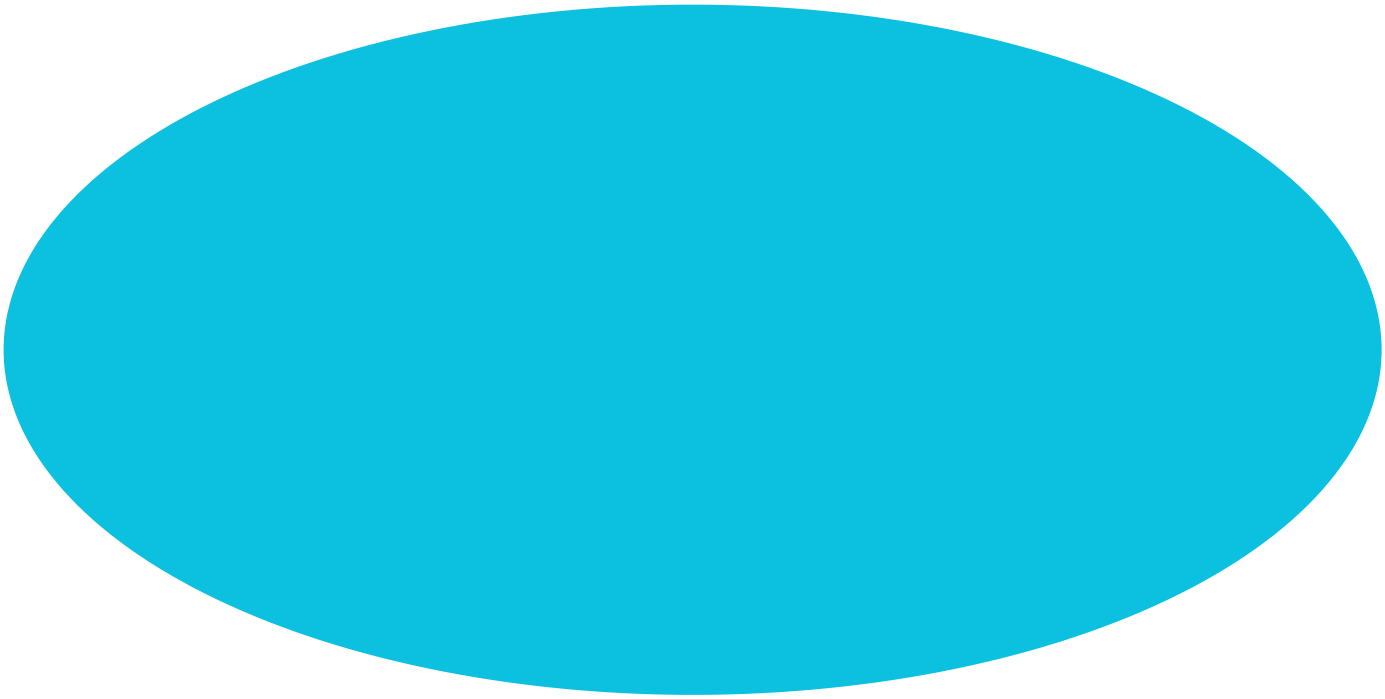

Circle the correct number of sides of each shapes.

1 0 2

How Many Sides?

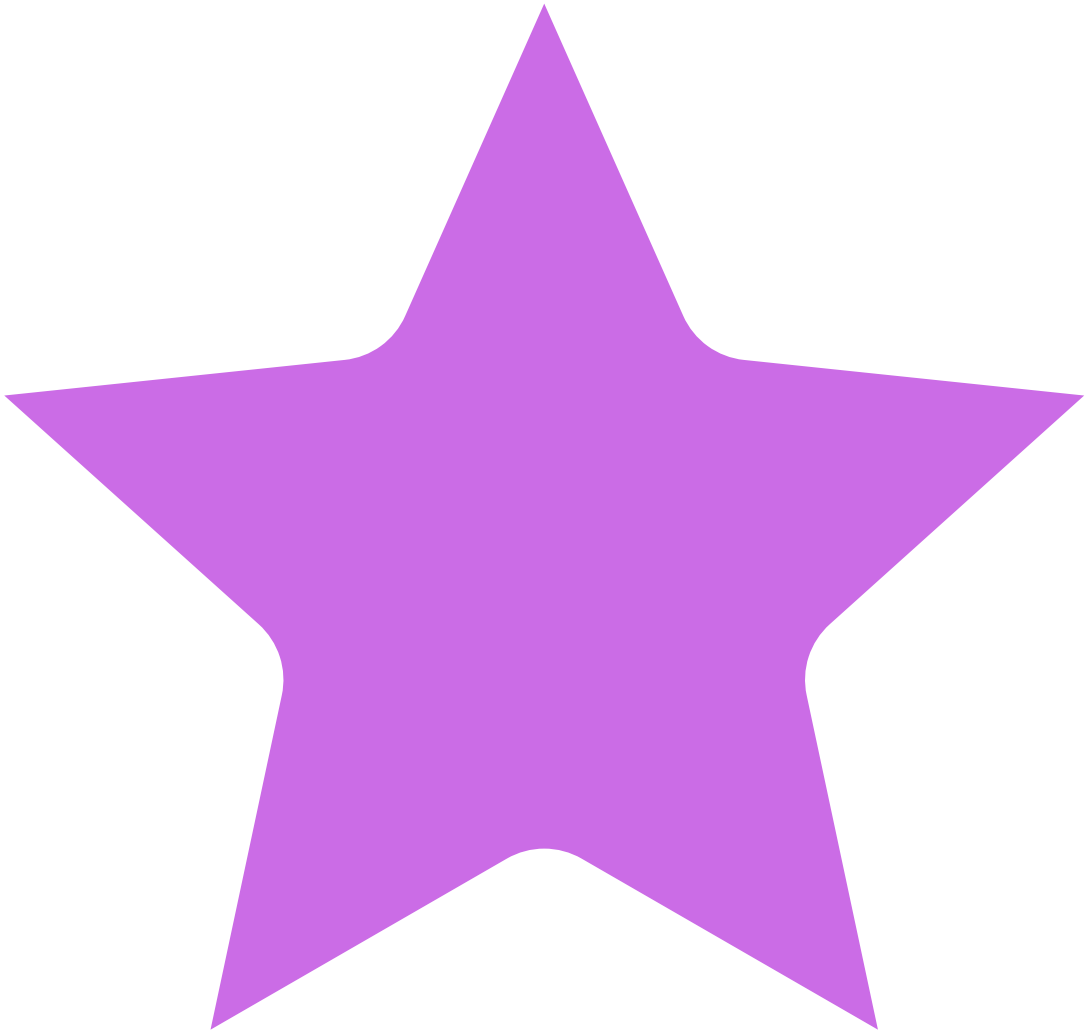

Circle the correct number of sides of each shapes.

7 5 6

How Many Sides?

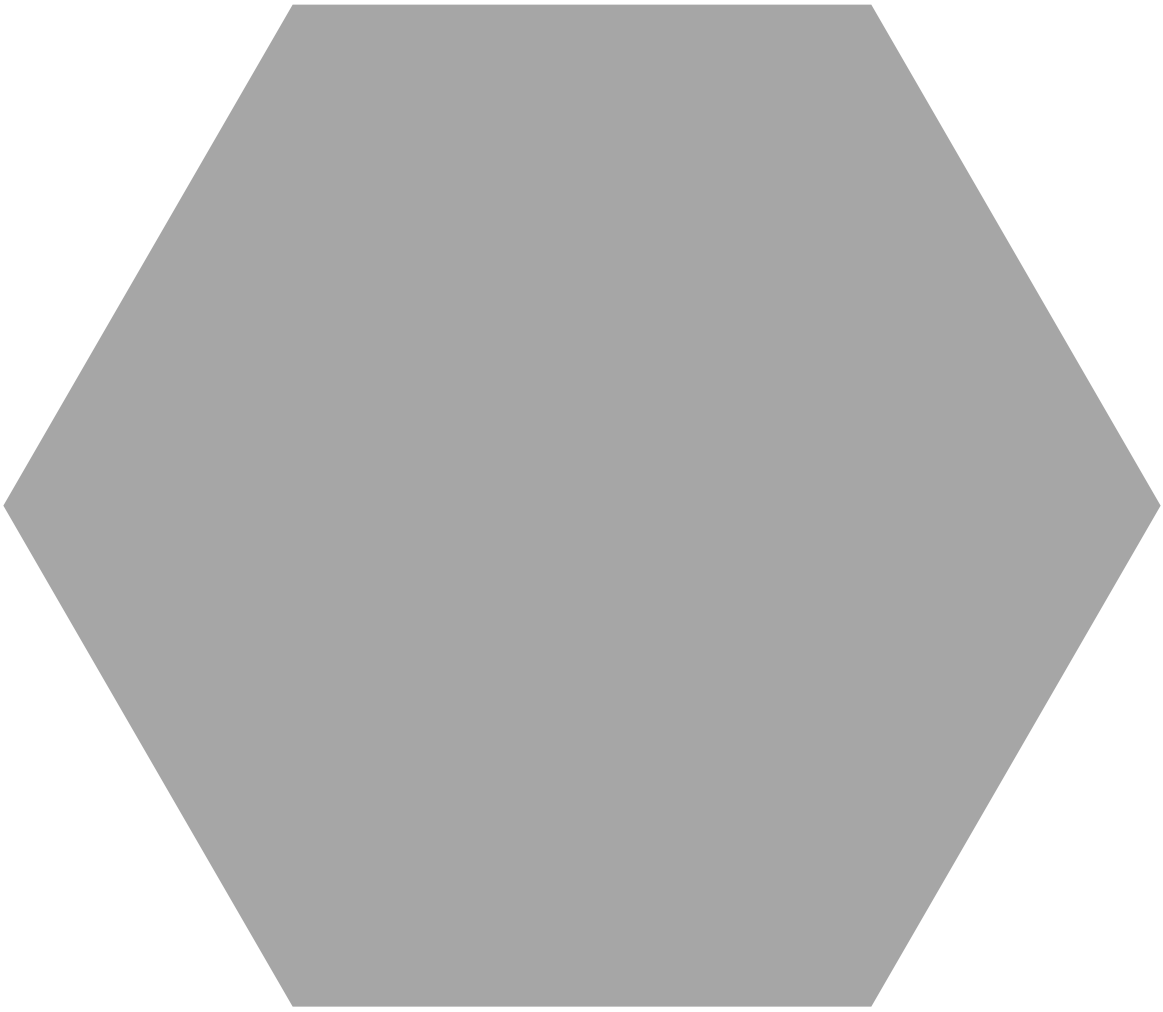

Circle the correct number of sides of each shapes.

7 6 5

How Many Sides?

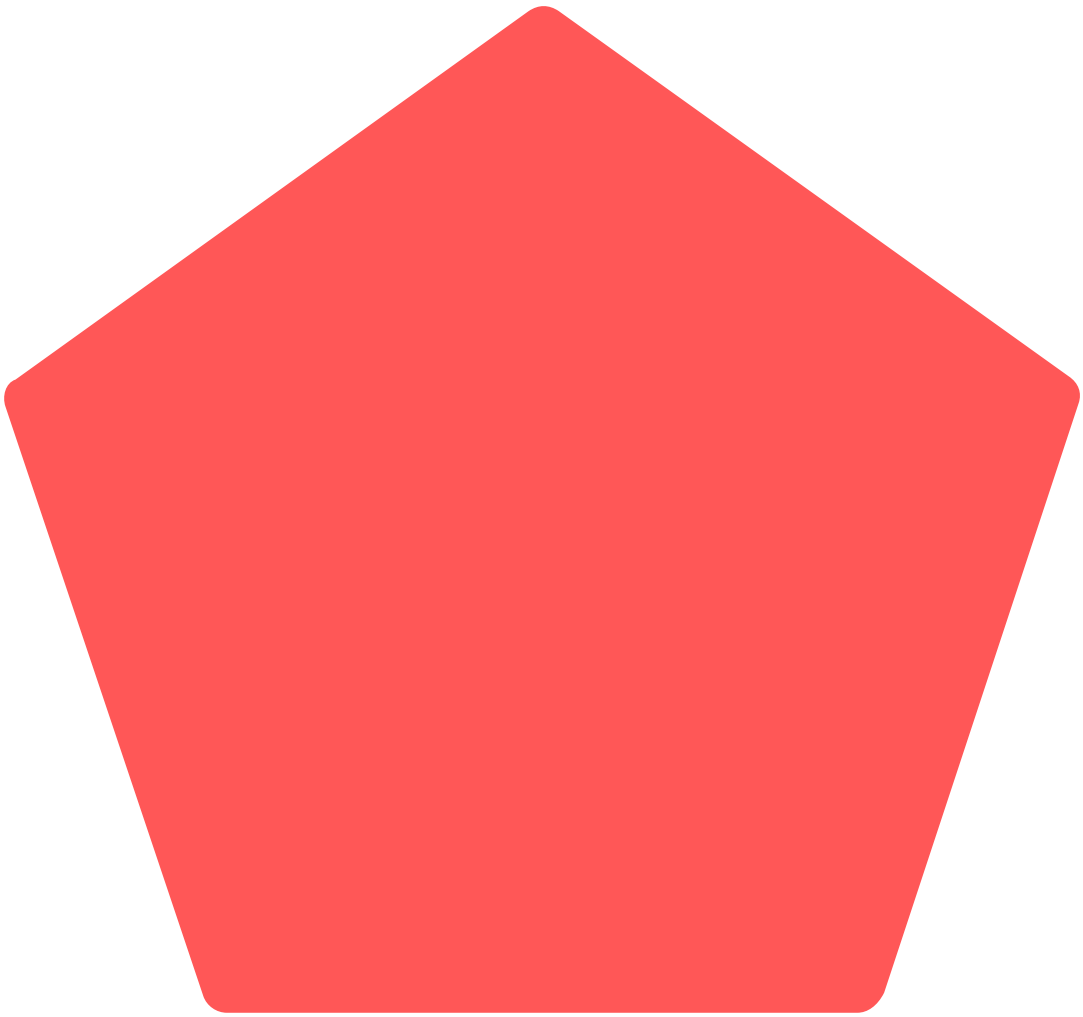

Circle the correct number of sides of each shapes.

5 6 7

How Many Sides?

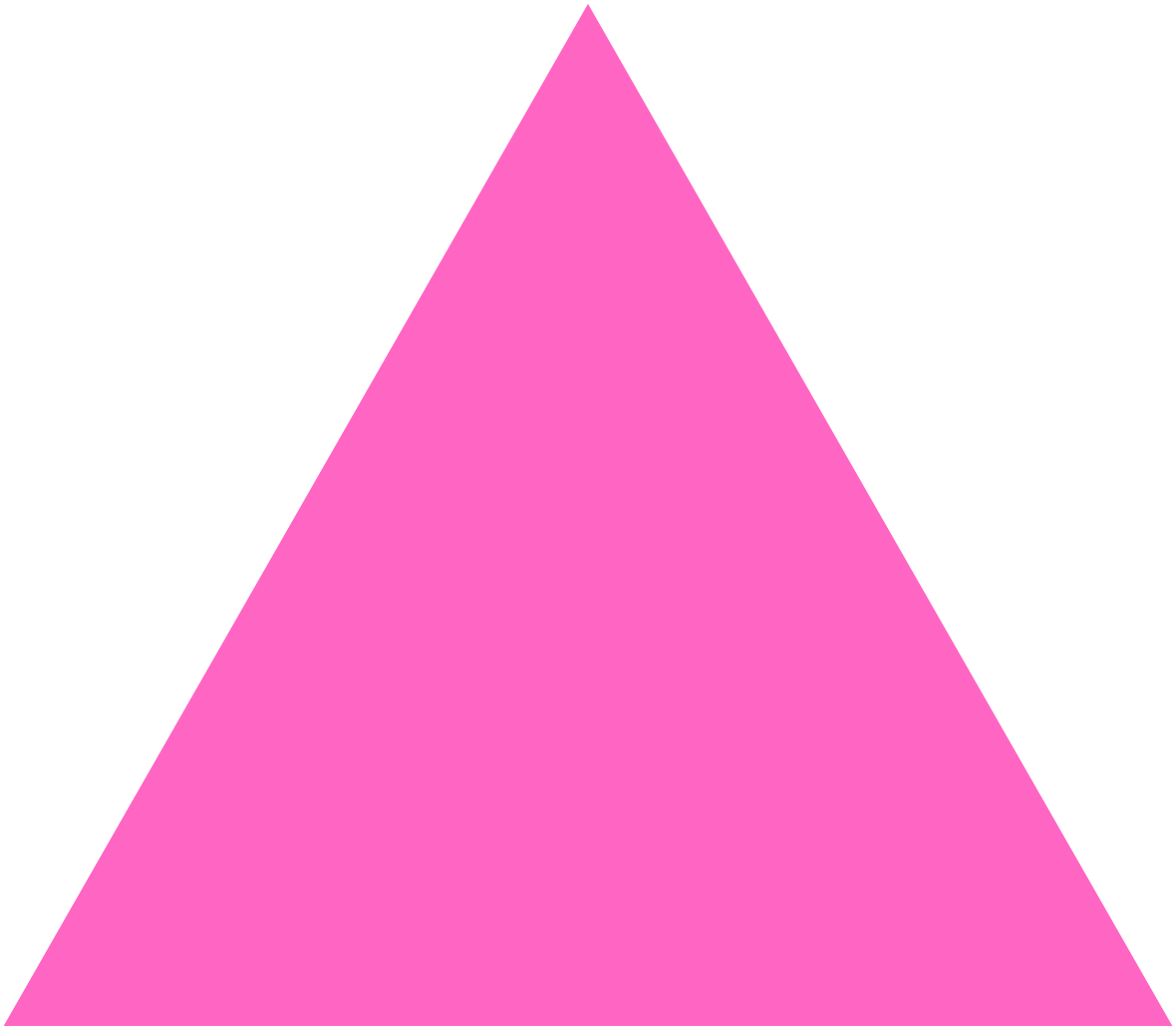

Circle the correct number of sides of each shapes.

1 0 3

How Many Sides?

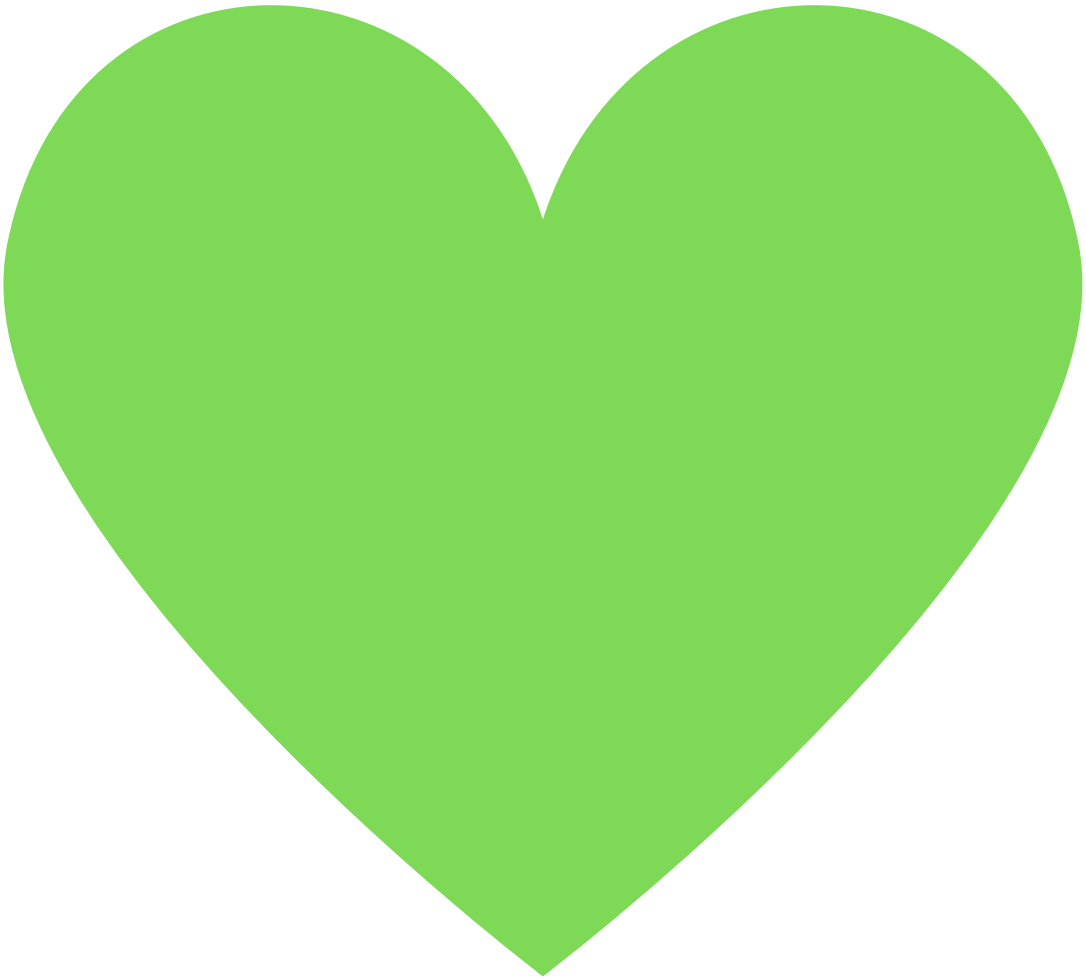

Circle the correct number of sides of each shapes.

1 0 2